NAME _____ DATE _____

OBSERVING THE OBJECTS

Solve. You may draw or cross off (X) by observing the objects.

1)

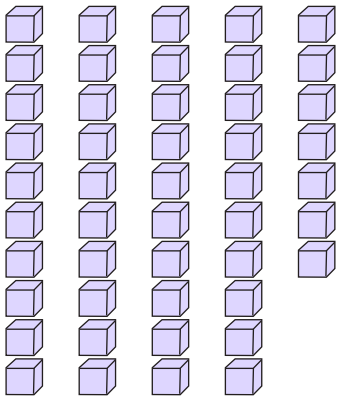

10 more than 47 is ___.

2)

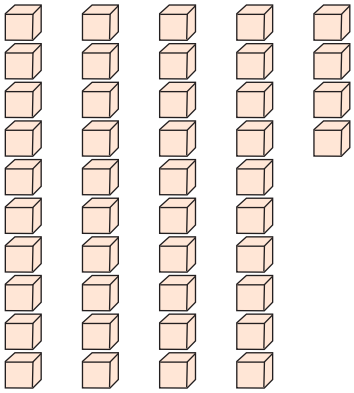

1 less than 44 is ___.

3)

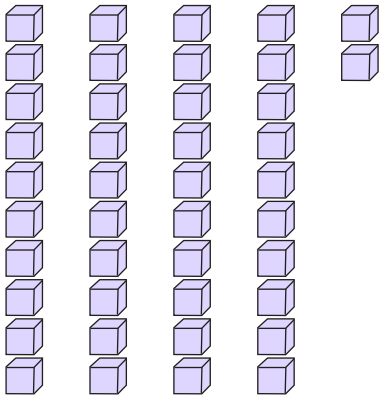

1 more than 42 is ___.

4)

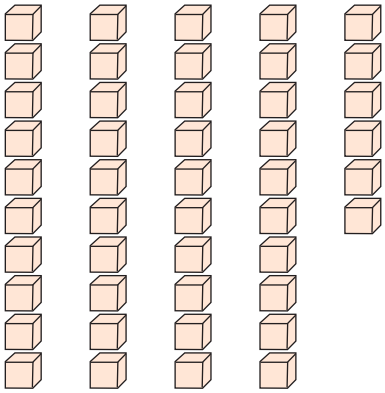

10 less than 46 is ___.

5)

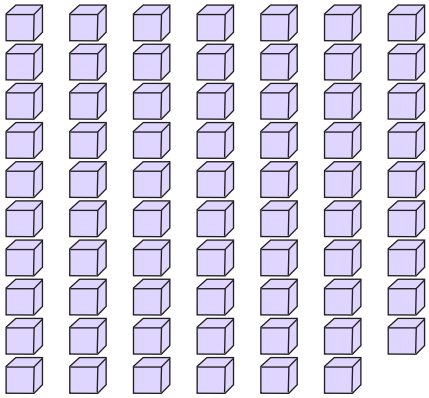

10 more than 69 is ___.

6)

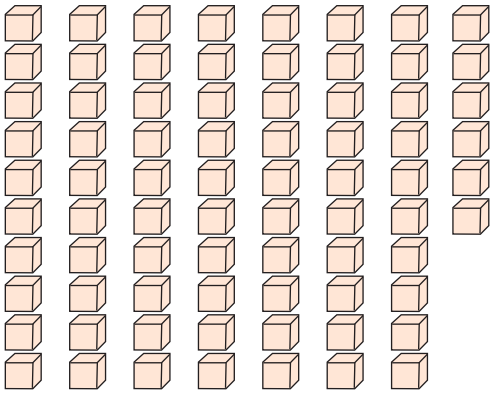

1 less than 76 is ___.

edubuzzkids.com © 2013. All Rights Reserved.